Halves and Quarters

Task 1

Shade the correct amount of each circle.
The first one has been done for you.

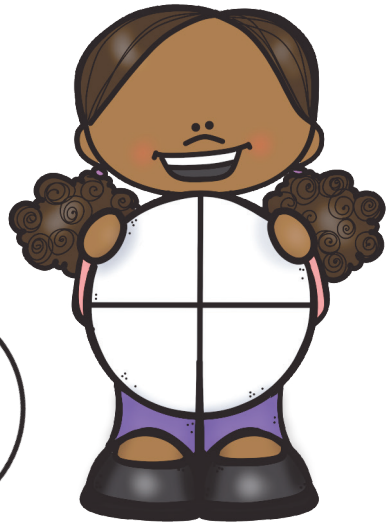

one quarter

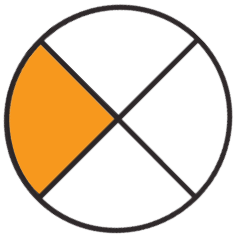

one half

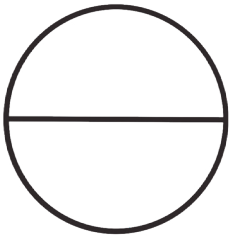

three quarters

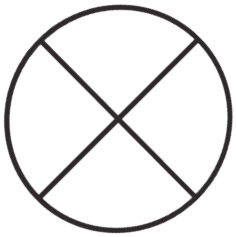

whole

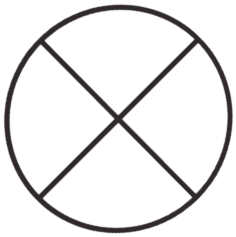

whole

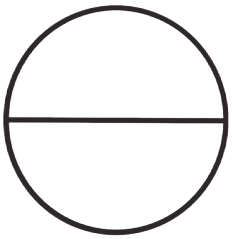

one quarter

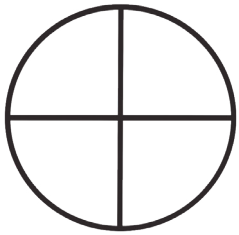

one half

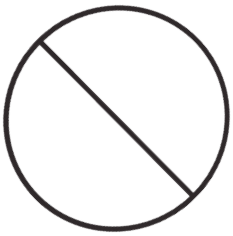

one half

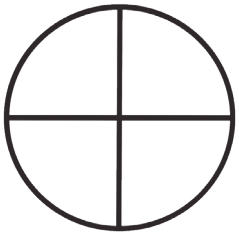

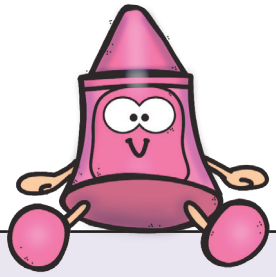

Task 2

Shade one half of this shape.

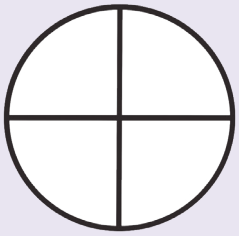

Shade two quarters of this shape.

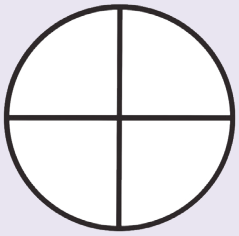

What do you notice?

Task 3 What is...

half of 6? ☐

one quarter of 8? ☐

half of 8? ☐

one quarter of 12? ☐

Halves and Quarters

Answers

Task 1

Shade the correct amount of each circle.
The first one has been done for you.

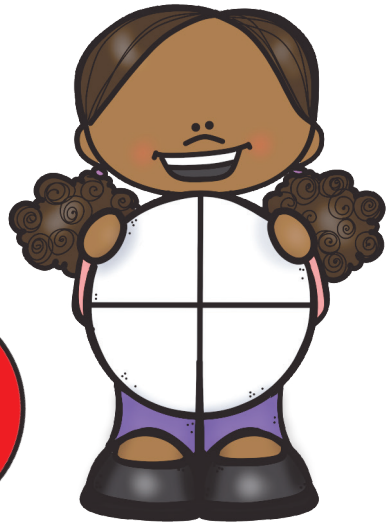

one quarter | one half | three quarters | whole

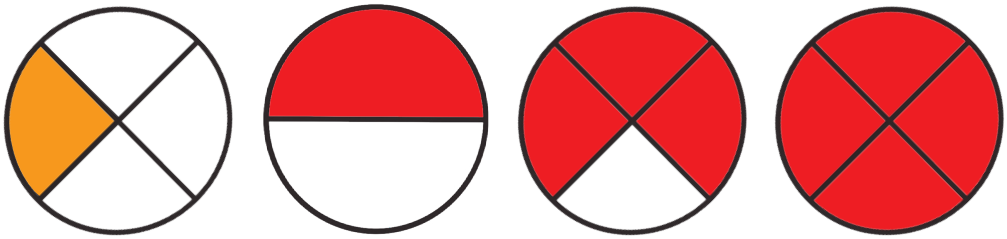

whole | one quarter | one half | one half

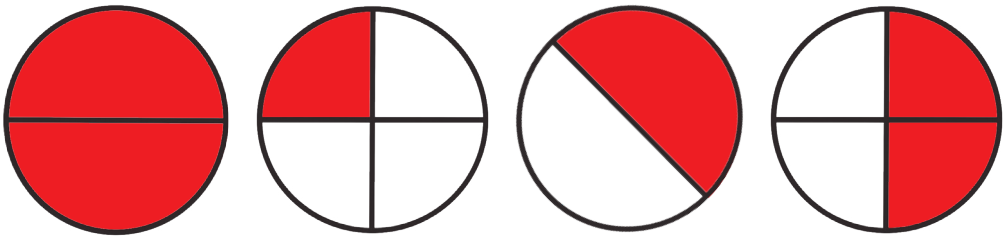

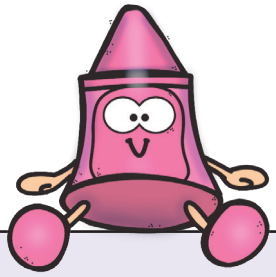

Task 2

Shade one half of this shape.

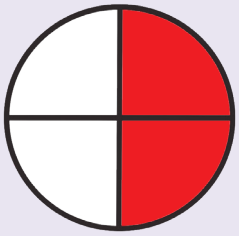

Shade two quarters of this shape.

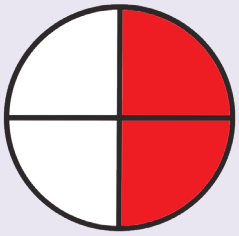

What do you notice?

One half is the same as two quarters.

Task 3 What is...

half of 6? **3**

one quarter of 8? **2**

half of 8? **4**

one quarter of 12? **3**