Quarter Past And Quarter To

Help Gary the Goat draw the minute hand and hour hand on each clock to show the time given. The first one has been done for you.

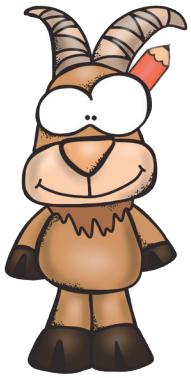

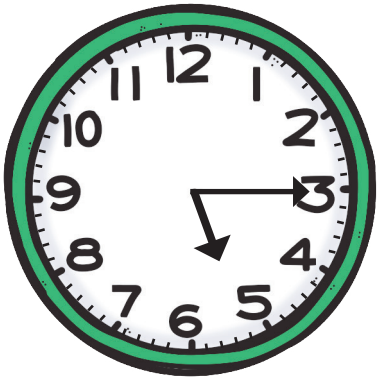

quarter past 5

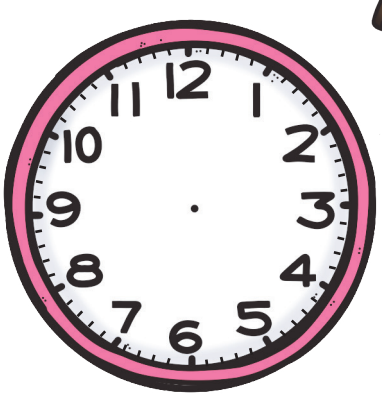

quarter to 12

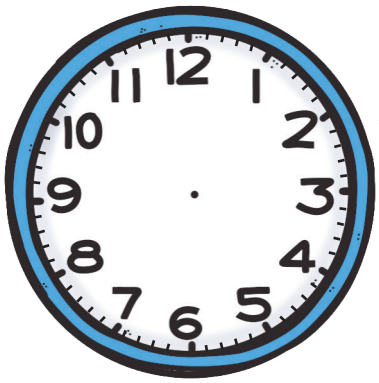

quarter to 5

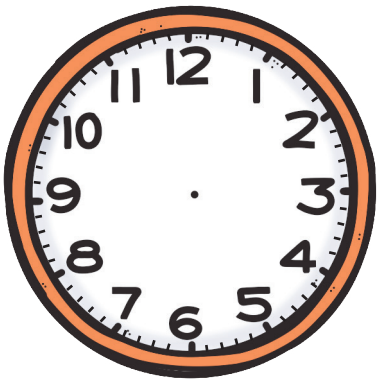

quarter past 11

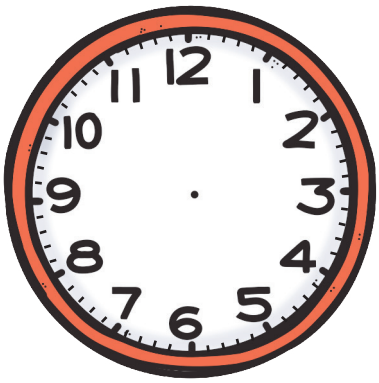

quarter past 8

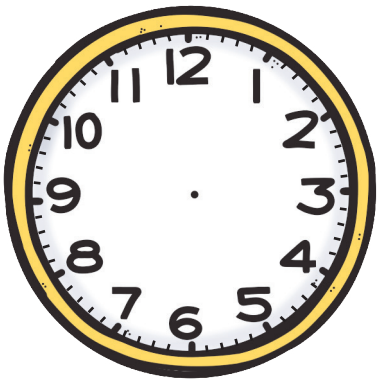

quarter past 7

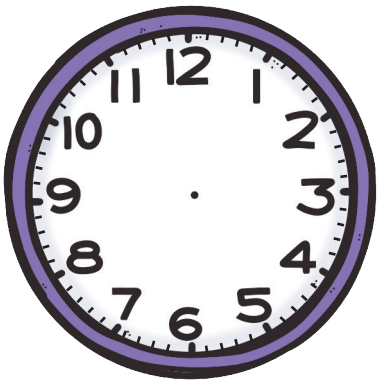

quarter to 1

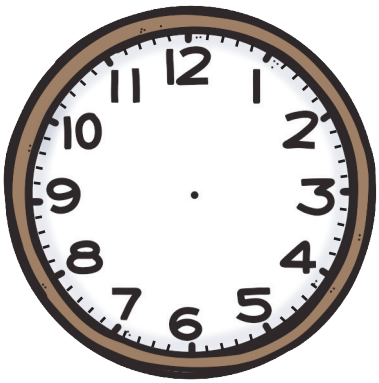

quarter past 2

Quarter Past And Quarter To

Answers

Help Gary the Goat draw the minute hand and hour hand on each clock to show the time given. The first one has been done for you.

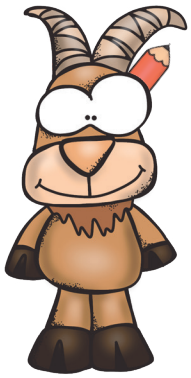

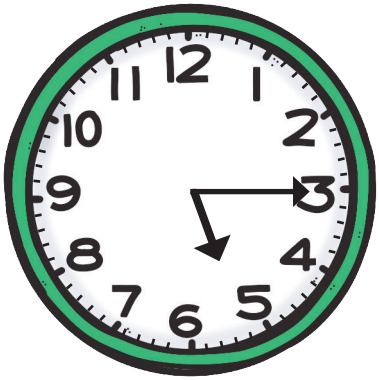

quarter past 5

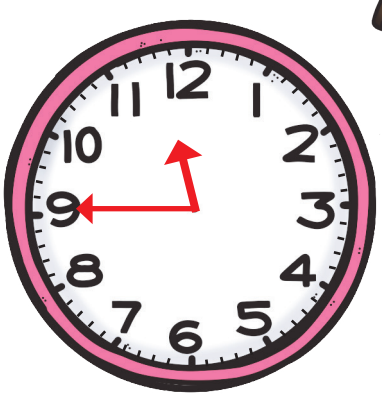

quarter to 12

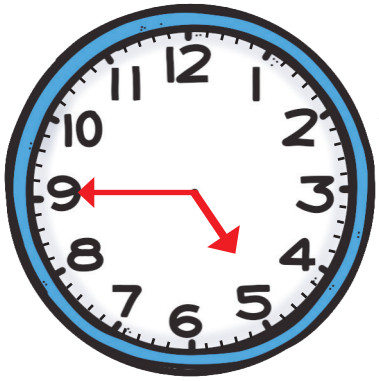

quarter to 5

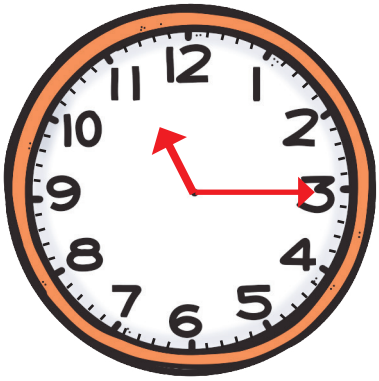

quarter past 11

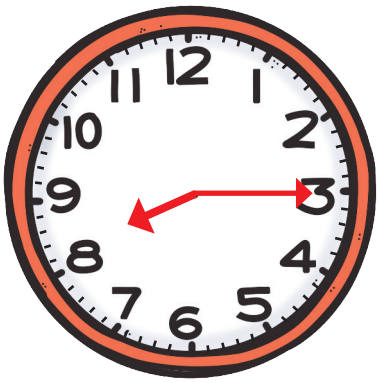

quarter past 8

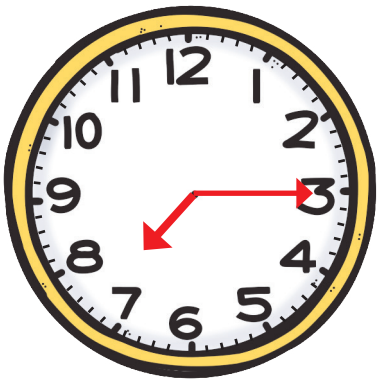

quarter past 7

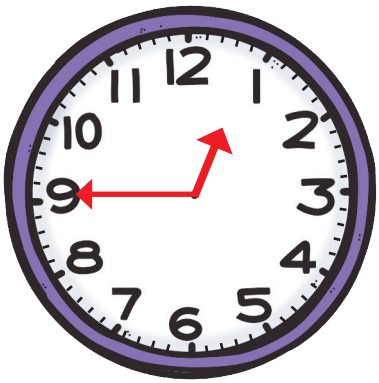

quarter to 1

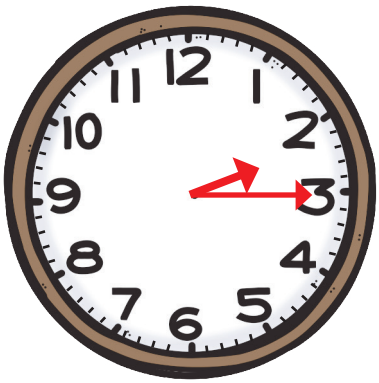

quarter past 2