Telling the Time to 5 Minutes

Can you help Layla the Llama tell the time?

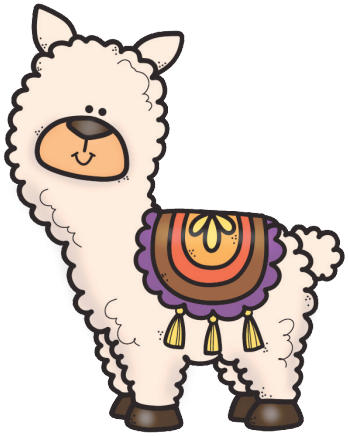

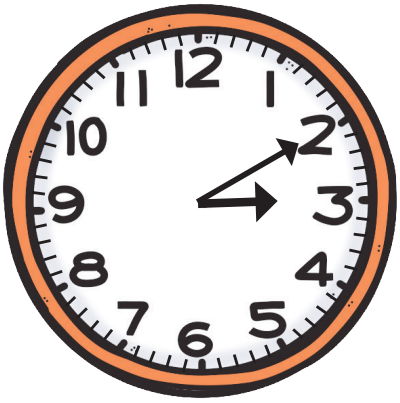

Circle the correct time shown on each clock.

half past 3

10 minutes past 3

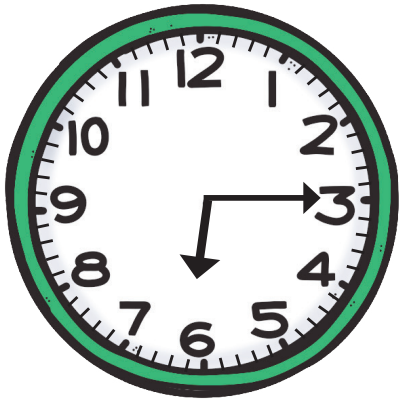

quarter past 6

3 o'clock

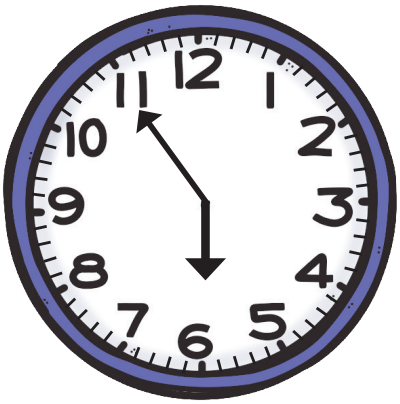

5 minutes to 6

6 o'clock

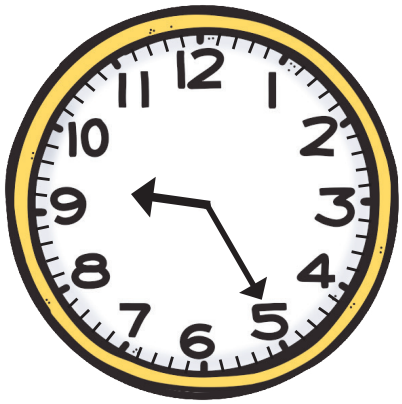

25 minutes past 9

10 o'clock

Telling the Time to 5 Minutes

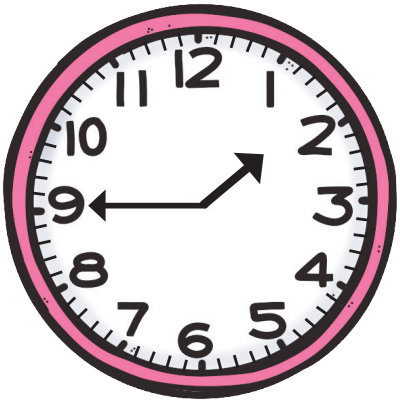

quarter to 2

20 minutes past 5

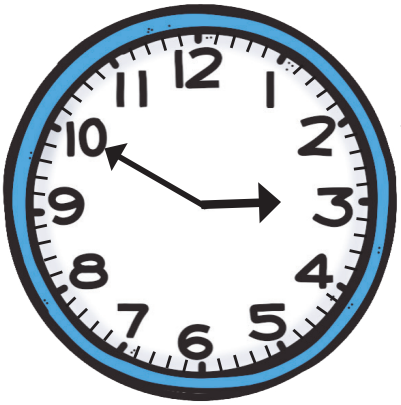

10 minutes to 3

half past 10

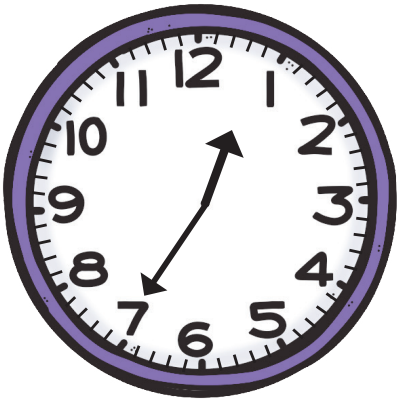

25 minutes to 1

10 minutes to 4

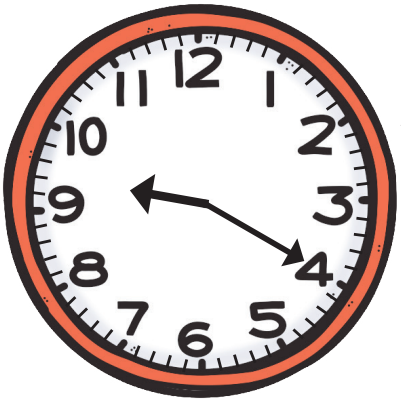

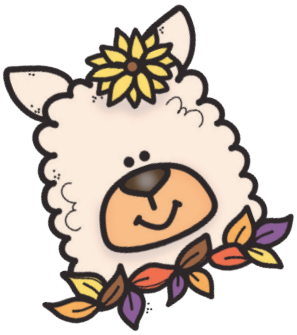

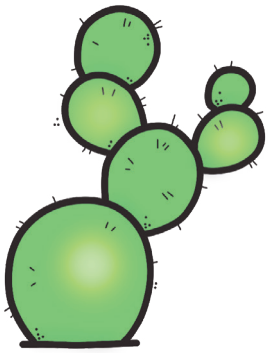

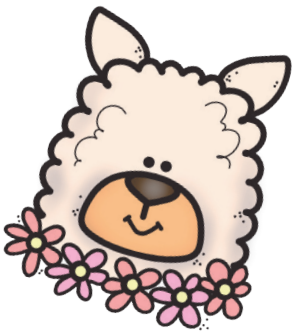

20 minutes past 9

4 o'clock

Telling the Time to 5 Minutes

Answers

Can you help Layla the Llama tell the time?

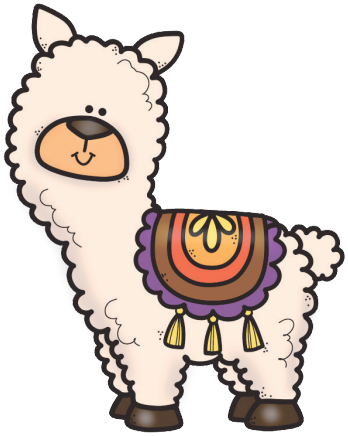

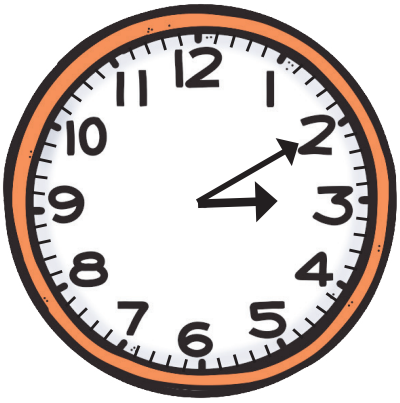

Circle the correct time shown on each clock.

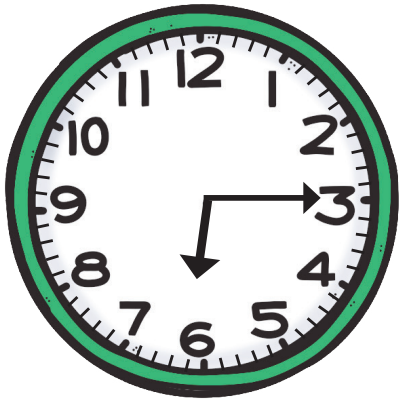

half past 3

10 minutes past 3

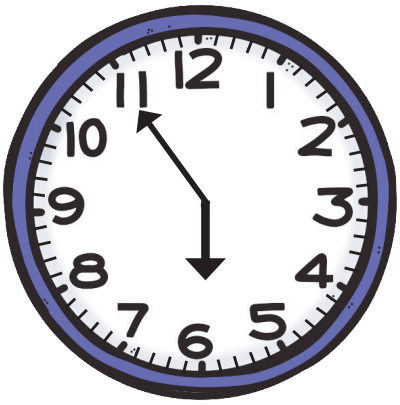

quarter past 6

3 o'clock

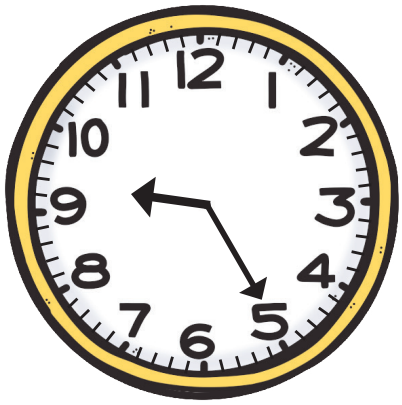

5 minutes to 6

6 o'clock

25 minutes past 9

10 o'clock

Telling the Time to 5 Minutes

Answers

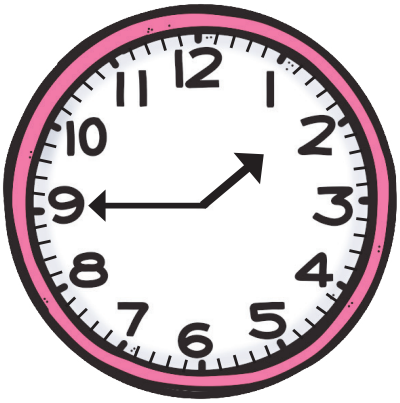

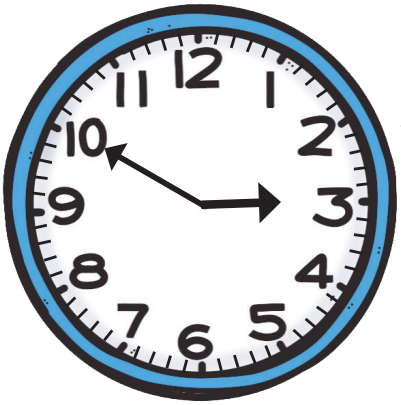

quarter to 2

20 minutes past 5

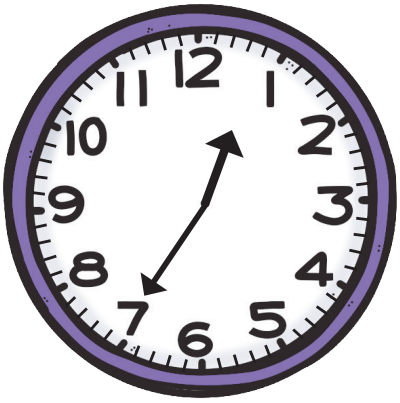

10 minutes to 3

half past 10

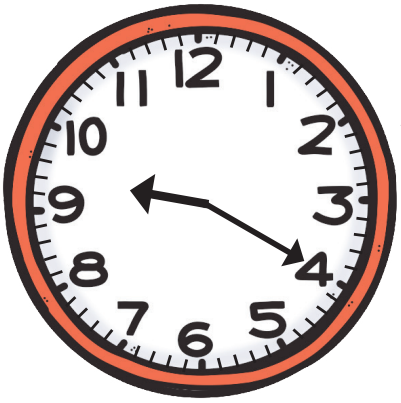

25 minutes to 1

10 minutes to 4

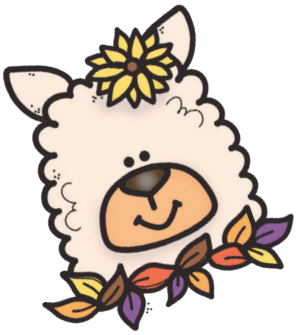

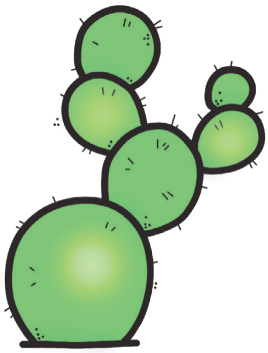

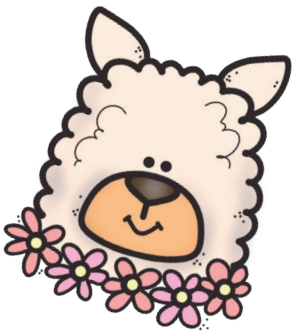

20 minutes past 9

4 o'clock